Homework – Year 1 – Term 2

Week 5 Due Thursday 20th May 2021

Number Bust

11

Tally Marks:

Even or **Odd**

Number before:	Number after:	Subtract 3:

Write these numbers in words.

6		8		2	

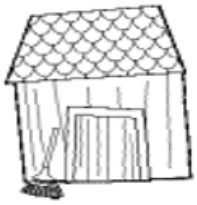

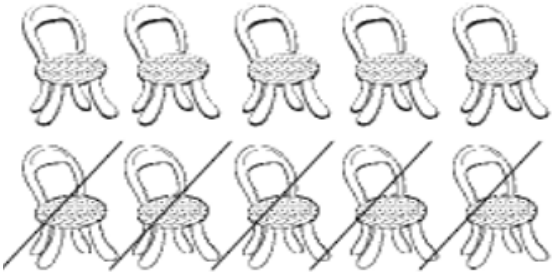

Draw a square on the right. Draw a triangle on the left.

10 – 5 = ☐

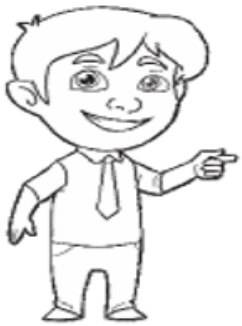

Write the missing days.

Sunday
Tuesday
Wednesday
Saturday

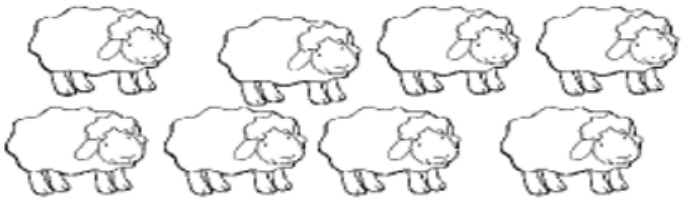

Colour half the sheep.