Homework – Year 1 – Term 2

Week 4 Due Thursday 13th May 2021

Number Bust

15

Tally Marks:

Even or **Odd**

Number before:

Number after:

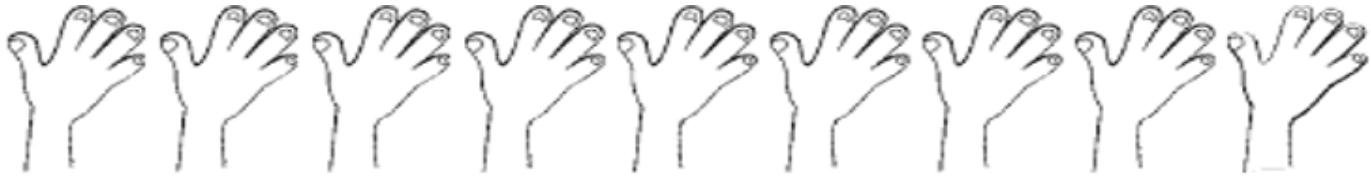

Subtract 3:

5	10					35	40	45

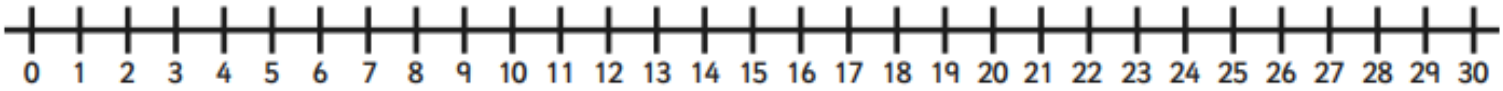

Use the number line to work out these subtraction questions.
Remember to jump backwards.

25 - 4 =	14 - 6 =	10 - 3 =
11 - 4 =	20 - 7 =	12 - 8 =
27 - 7 =	30 - 4 =	10 - 8 =
19 - 6 =	28 - 9 =	20 - 5 =