Homework – Year 1 – Term 2

Week 2 Due Thursday 29th April 2021

Number Bust

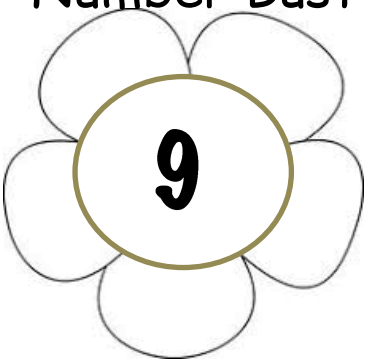

Tally Marks:

Even or **Odd**

Double it:

Add 10:

Subtract 5:

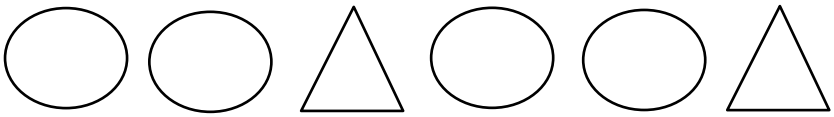

Finish the pattern.

____ ____ ____

Circle 3 groups of ten sticks.

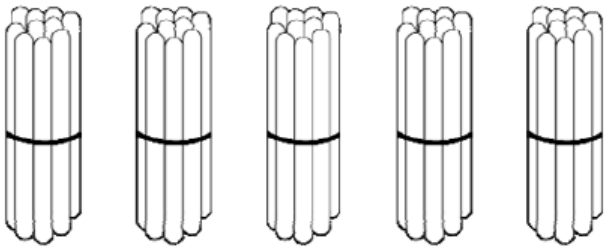

Finish the sum.

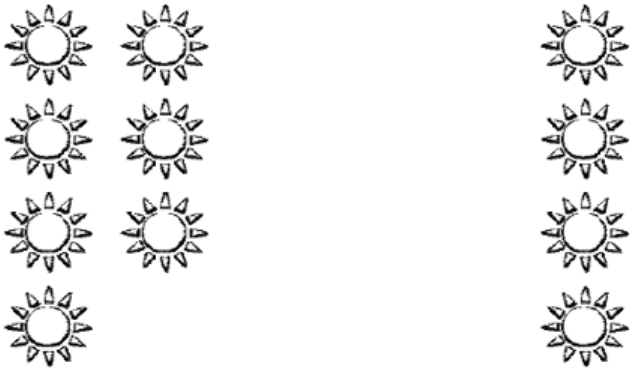

☐ + ☐ = ☐

One more than 22 is ☐

Draw a line to match the coin to its name.

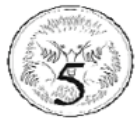	ten cents
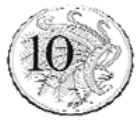	fifty cents
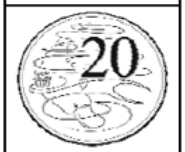	two dollars
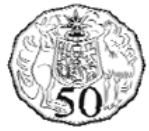	five cents
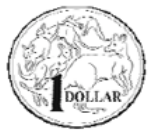	one dollar
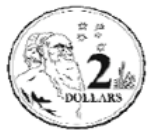	twenty cents