Homework – Year 1 – Term 1

Week 6 Due Thursday 4th March 2021

Number Bust

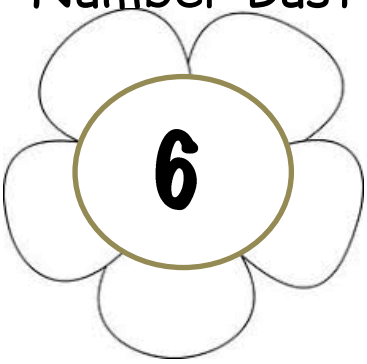

Tally Marks:

Even or **Odd**

Double it:

Add 10:

Subtract 5:

Write the missing number.

19 [ ] 21 12 [ ] 14 26 [ ] 28

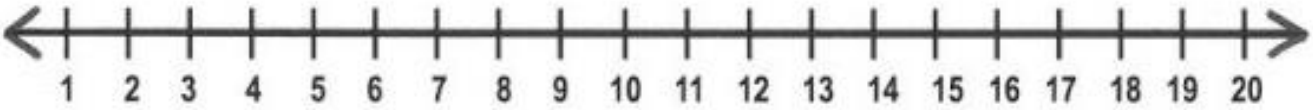

Use the number line to answer the addition problems. Remember to jump forwards from the larger number.

5 + 4 = _____ 6 + 3 = _____ 10 + 5 = _____ 16 + 3 = _____

7 + 5 = _____ 8 + 2 = _____ 19 + 1 = _____ 13 + 4 = _____

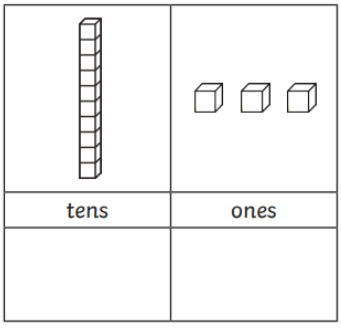

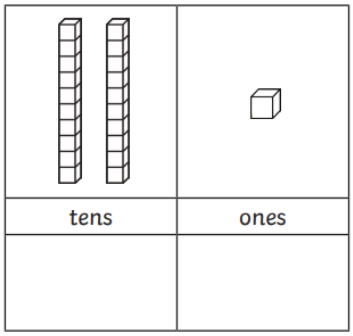

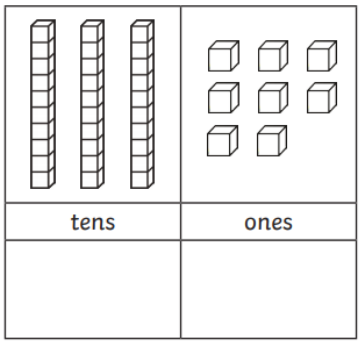

How many tens and ones?