Homework - Year 1 - Term 1

Week 5 Due Thursday 25th February 2021

Number Bust

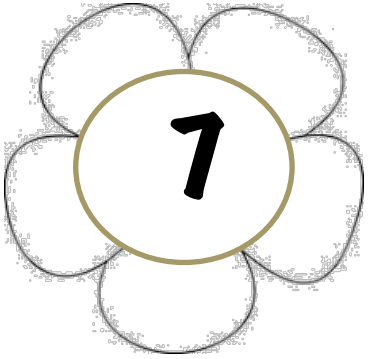

Tally Marks:	Even or Odd		
	Double it:	Add 10:	Subtract 5:

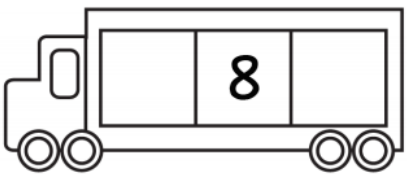

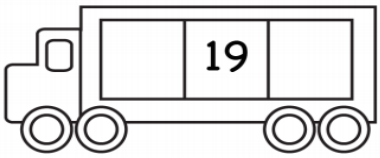

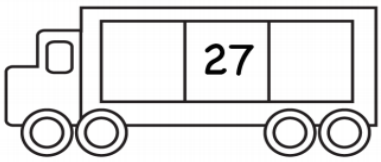

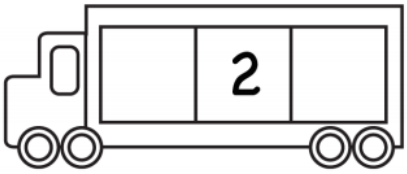

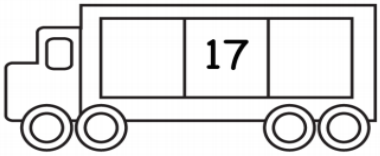

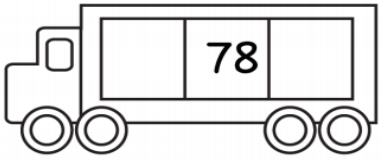

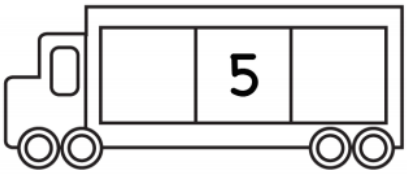

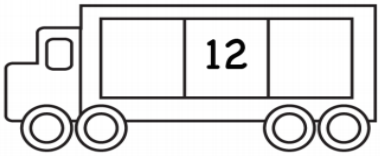

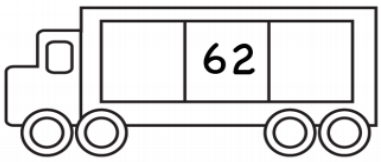

Write the numbers that come before and after the number in the middle of the trucks.

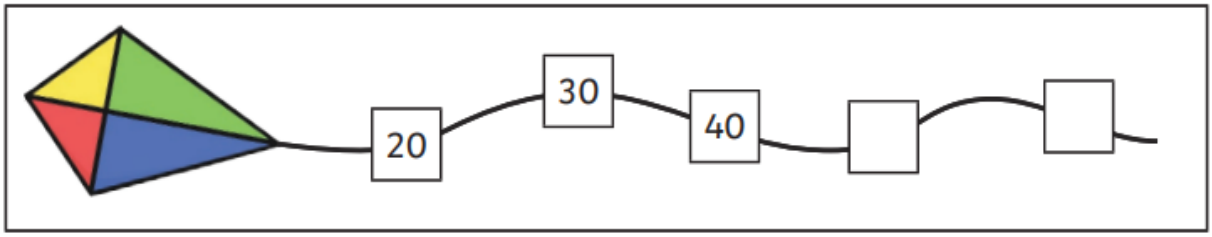

Fill in the missing numbers by counting in tens. Use the number line to help you.

10	20	30	40	50	60	70	80	90	100